© 2011 LWTL faculty team

Quick Review of Electricity

Power

P = power = work performed per unit time

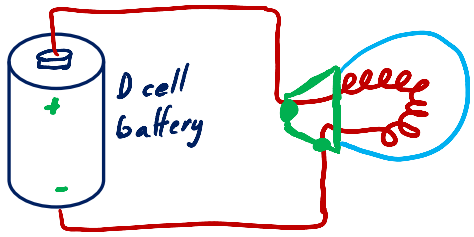

CLASS PROBLEM: If a D-cell battery supplies 2W of power to a small bulb, then find
(a) the current through the bulb, and
(b) the resistance of the bulb.

© 2011 LWTL faculty team

EQUIVALENT RESISTANCE

①

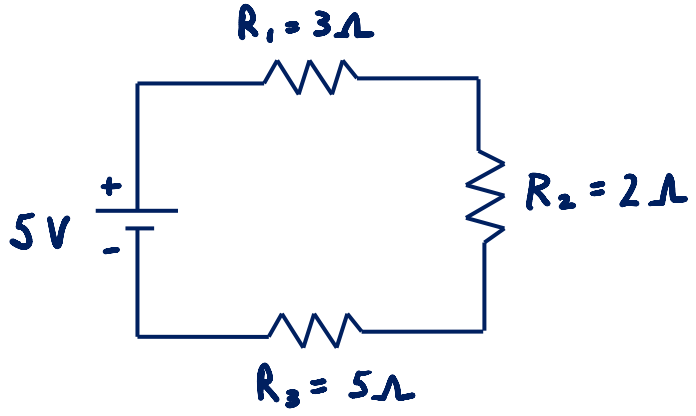

Resistors in Series

②

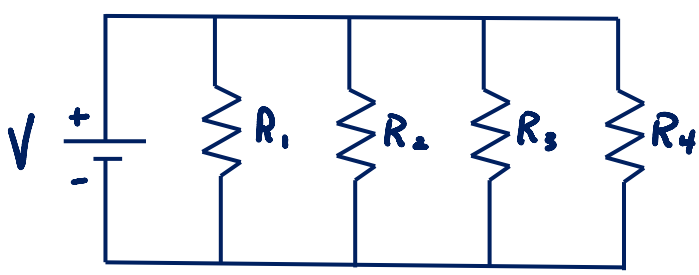

Resistors in Parallel

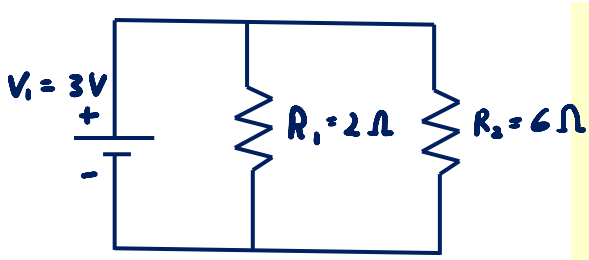

CLASS PROBLEM: Consider the circuit depicted below.

(a) What is the total current supplied to the resistors (the current that leaves the power source)?

(b) How much power is consumed by the resistors?

© 2011 LWTL faculty team

NOTE: Solve the previous problem using Mathcad before proceeding (solution is available on the website).

③

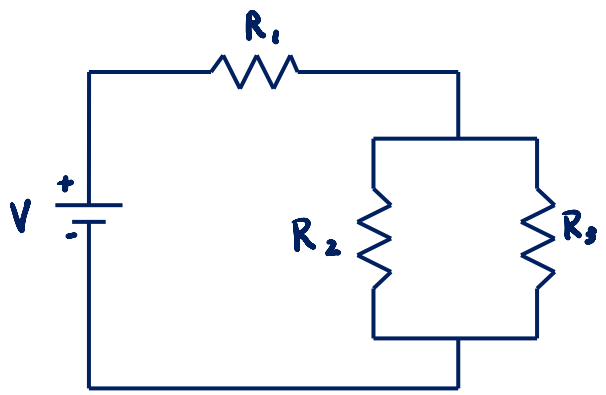

Combined series and parallel circuits

TIPS:

1. Combine adjacent series resistors.
2. Compute the equivalent resistance of each "bank" of parallel resistors.
3. Repeat steps 1 and 2 above until Req is found.